Maha Bodhi School
2019 Preliminary Examination
Primary 6
Mathematics
Paper 1
(Booklet A)

Name : _____ ( )

Class : Primary 6 _____

Date : 27 August 2019

Total duration for Booklets A and B: 1 hour

INSTRUCTIONS TO CANDIDATES:

1. Write your Index No. in the boxes at the top right hand corner.
2. Do not turn over this page until you are told to do so.
3. Follow all instructions carefully.
4. Answer all questions.
5. Shade your answers in the Optical Answer Sheet (OAS) provided.
6. The use of calculators is **NOT** allowed.

This booklet consists of 7 printed pages.

Solutions at https://www.sgtestpaper.com/

Questions 1 to 10 carry 1 mark each. Questions 11 to 15 carry 2 marks each.
For each question, four options are given. One of them is the correct answer.
Make your choice (1, 2, 3 or 4) and shade your answer on the Optical Answer Sheet.

(20 marks)

---

1. In which one of the following numbers does the digit 6 have the smallest value?

(1) 76 859

(2) 68 597

(3) 597 684

(4) 498 765

2. A tailor had 5 m of cloth. He used $\frac{3}{8}$ of it. How much cloth had he left?

(1) $4\frac{5}{8}$ m

(2) $4\frac{3}{8}$ m

(3) $3\frac{1}{8}$ m

(4) $1\frac{7}{8}$ m

3. The length of a double-decker bus in Singapore is about _____.

(1) 11 cm

(2) 11 m

(3) 110 cm

(4) 110 m

Solutions at https://www.sgtestpaper.com/

4.

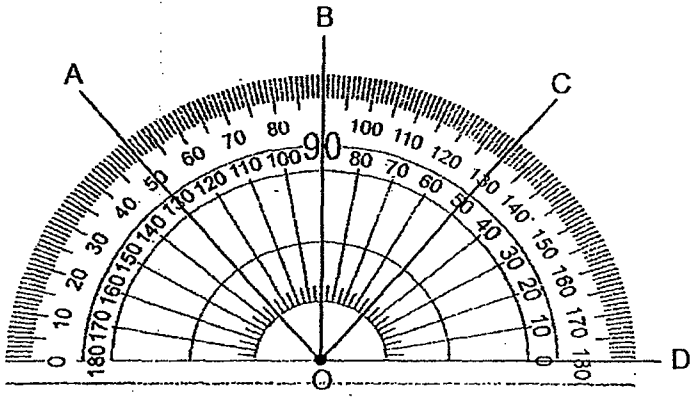

Study the straight lines on the protractor below.
Which two angles are equal?

(1) ∠AOC = ∠BOD
(2) ∠AOB = ∠BOC
(3) ∠BOC = ∠COD
(4) ∠AOB = ∠COD

5. Find the average of the following numbers.

10	18	26	30

(1) 18
(2) 21
(3) 26
(4) 28

6. A machine packs 25 apples into a box in 1 minute. At the same rate, how many apples can be packed in 1 hour 40 minutes?

(1) 1000
(2) 1500
(3) 2500
(4) 3500

Solutions at https://www.sgtestpaper.com/

7.

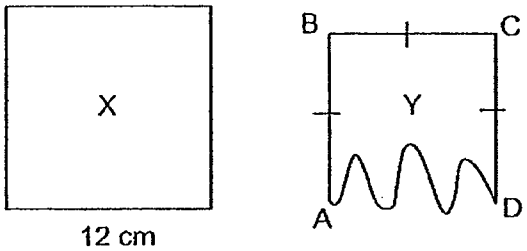

A string was used to form Square X. The string was then used to form Figure Y with three straight sides and one curved side.
Square X has the same perimeter as Figure Y with AB = BC = CD = 10 cm.
Find the length of the curved side AD.

(1) 10 cm
(2) 12 cm
(3) 18 cm
(4) 30 cm

8.

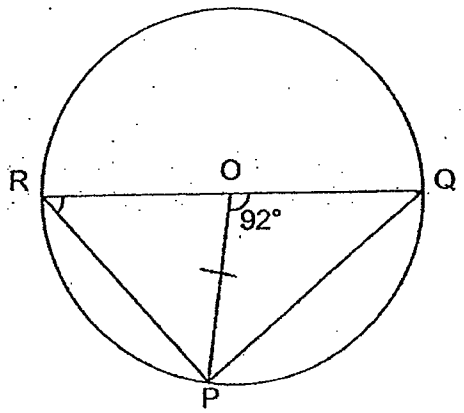

In the diagram below, O is the centre of the circle and RQ is its diameter. RPQ is a triangle and P, Q and R are points on the circumference of the circle.
$\angle QOP = 92°$, find $\angle ORP$.

(1) 41°
(2) 44°
(3) 46°
(4) 88°

Solutions at https://www.sgtestpaper.com/

9.

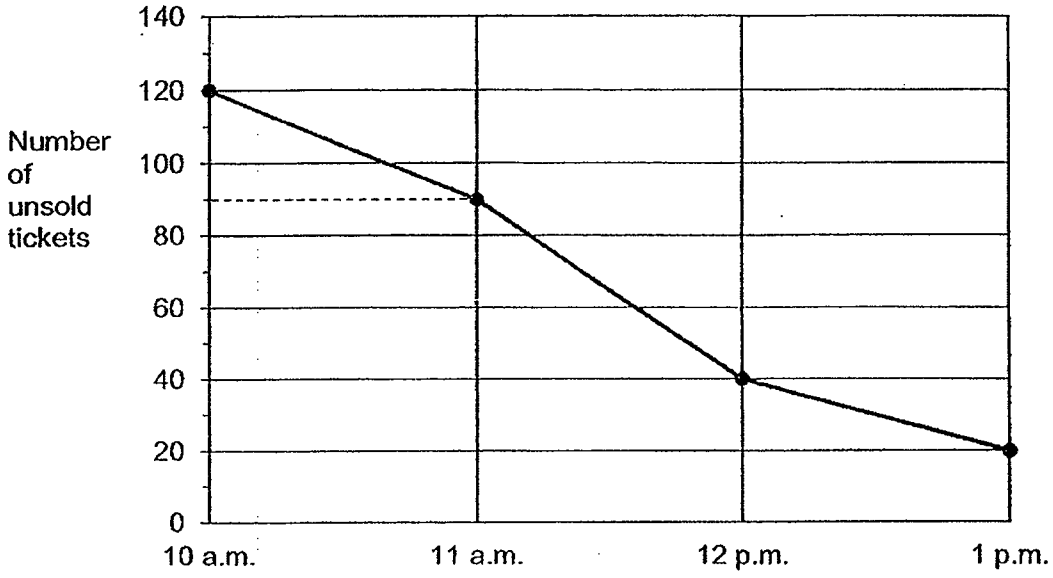

The ticketing office at a cinema opens at 10 a.m.

The line graph below shows the number of unsold tickets at the ticketing office after three hours.

How many tickets were sold in the first hour?

(1) 120

(2) 90

(3) 30

(4) 20

10. At 11:00 a.m., a car left Town X for Town Y travelling at a speed of 80 km/h. At the same time, another car left Town Y for Town X travelling at a speed of 100 km/h. They did not change their speeds throughout. The distance between the two towns was 540 km. At what time did the cars pass each other?

(1) 1 p.m.

(2) 2 p.m.

(3) 3 p.m.

(4) 4 p.m.

Solutions at https://www.sgtestpaper.com/

11.

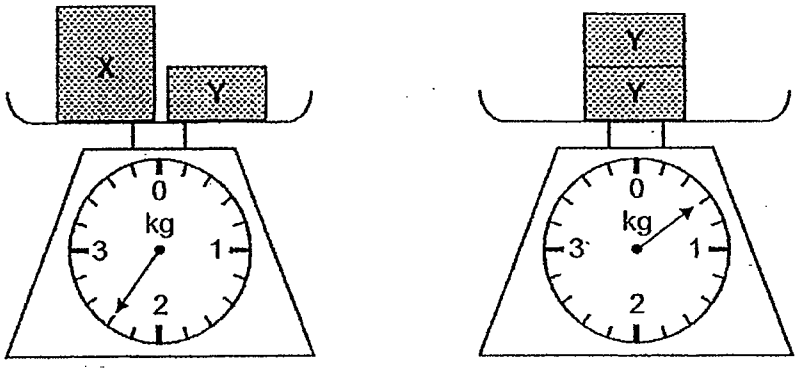

What is the mass of Box X?

(1) 0.3 kg
(2) 1.8 kg
(3) 1.9 kg
(4) 2.1 kg

12. Plank A is 1.5 m longer than Plank B.
Plank A is 60 cm longer than Plank C. The total length of the three planks is 12.6 m.
Find the length of Plank B.

(1) 3.4 m
(2) 3.5 m
(3) 4.3 m
(4) 4.9 m

13. 25% of the books in a library are Malay books. 40% of the remainder are Chinese books. The rest are English books. What percentage of the books are English books?

(1) 30%
(2) 35%
(3) 45%
(4) 55%

Solutions at https://www.sgtestpaper.com/

14.

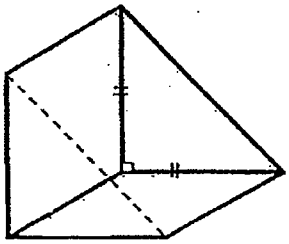

Which one of the following can be the net of the solid shown below?

(1)

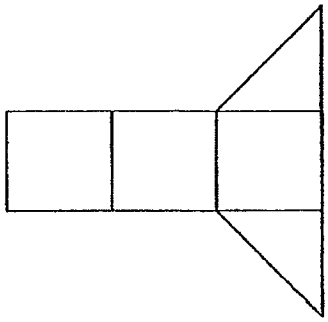

(2)

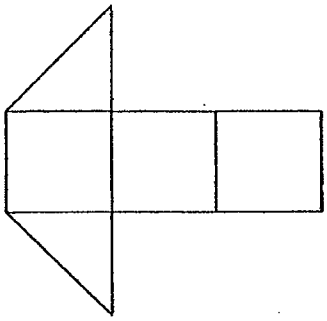

(3)

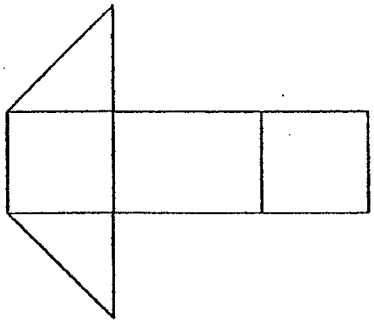

(4)

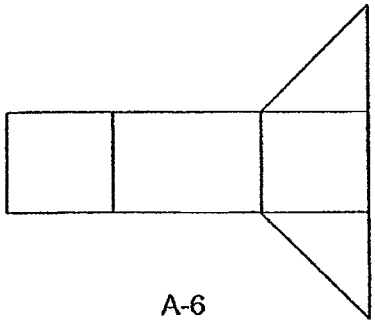

Solutions at https://www.sgtestpaper.com/

15.

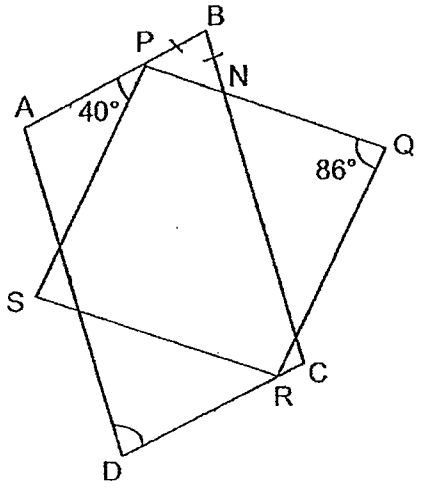

In the diagram below, ABCD is a parallelogram and PQRS is a rhombus. PB = BN, $\angle APS = 40°$ and $\angle PQR = 86°$. Find $\angle ADC$.

(1) 72°

(2) 88°

(3) 92°

(4) 94°

Solutions at https://www.sgtestpaper.com/

Solutions at https://www.sgtestpaper.com/

Maha Bodhi School
2019 Preliminary Examination
Primary 6
Mathematics
Paper 1
(Booklet B)

Name : _____ ( ) Marks: 25

Class : Primary 6 _____

Date : 27 August 2019

Total Duration for Booklets A and B: 1 hour

INSTRUCTIONS TO CANDIDATES:

1. Write your Index No. in the boxes at the top right hand corner.
2. Do not turn over this page until you are told to do so.
3. Follow all instructions carefully.
4. Answer all questions.
5. Write all your answers in this booklet.
6. The use of calculators is **NOT** allowed.

This booklet consists of 8 printed pages.

Solutions at https://www.sgtestpaper.com/

Questions **16** to **20** carry **1** mark each. Write your answers in the spaces provided.
For questions which require units, give your answers in the units stated. (5 marks)

---

16. Write 17 hundreds in numerals.

Ans: _____

17.

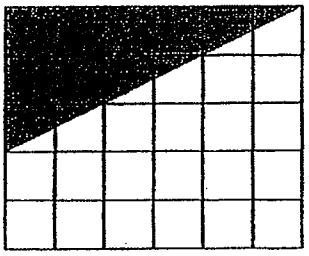

The rectangle shown below is made up of 30 identical squares.
What fraction of the rectangle is shaded? Leave your answer in the simplest form.

Ans: _____

18.

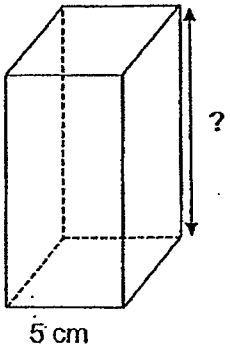

A solid cuboid has a square base of side 5 cm. It has a volume of 300 cm^3.
What is its height?

Ans: _____cm

/ 3

Solutions at https://www.sgtestpaper.com/

19. The average mass of five objects is 2.4 kg.
The total mass of four of the objects is 10.8 kg.
What is the mass of the fifth object?

Ans: _____ kg

20. A duck has a mass of $3y$ kg.

A kitten is 3 kg heavier than the duck.

Find the total mass of the two animals in terms of y.

Ans: _____ kg

/ 2

Solutions at https://www.sgtestpaper.com/

Questions **21** to **30** carry 2 marks each. Show your working clearly and write your answers in the spaces provided. For questions which require units, give your answers in the units stated. (20 marks)

21.

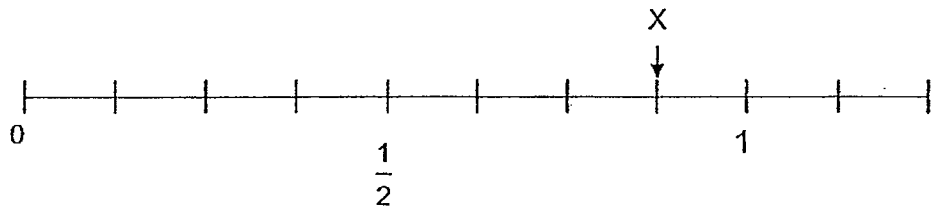

In the number line below, what is the value of X?
Give your answer as a decimal.

Ans: _____

22.

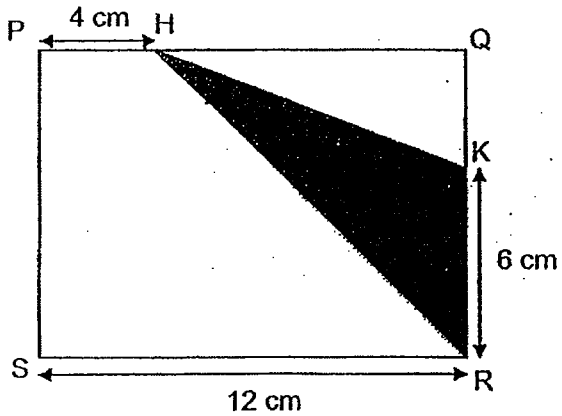

In the figure below, PQRS is a rectangle.
H and K are points on PQ and QR respectively such that PH = 4 cm and KR = 6 cm.
Find the area of the shaded triangle HKR.

Ans: _____ cm^2

/ 4

Solutions at https://www.sgtestpaper.com/

23.

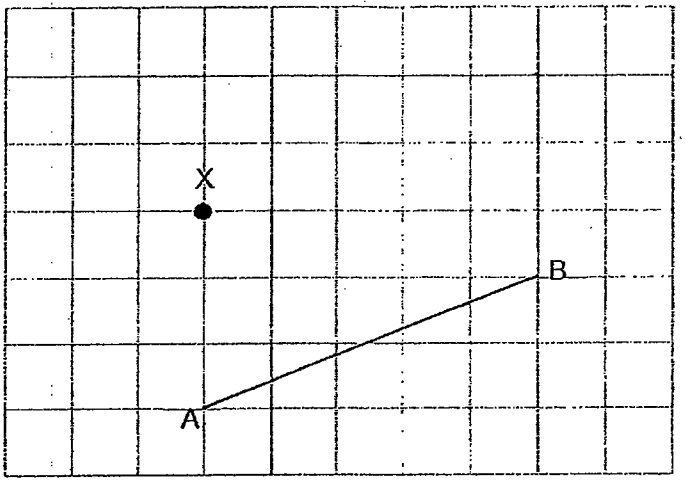

In the grid below, draw a line parallel to AB and passing through X.

24.

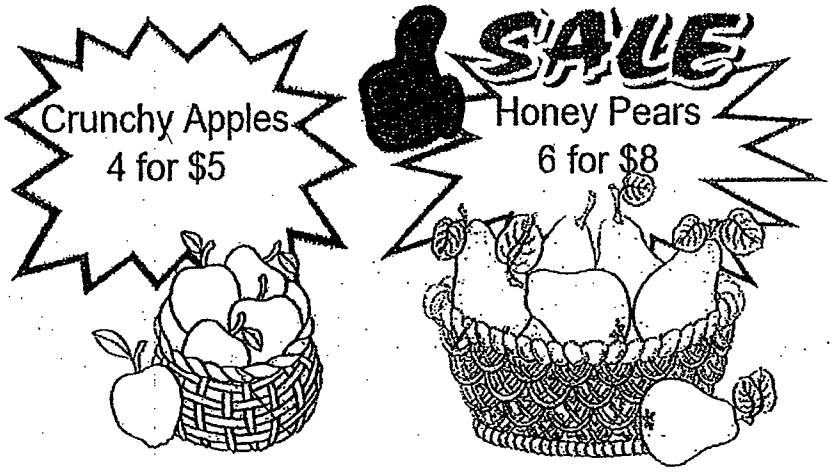

Apples are sold at four for $5 and pears are sold at six for $8.
Kishan bought the same number of apples and pears.
What is the least amount of money he could have spent?

Ans: $ _____

/ 4

Solutions at https://www.sgtestpaper.com/

25. Sulaiman and Susan brought different amounts of money to school.

Sulaiman spent $\frac{1}{2}$ of his money and Susan spent $\frac{1}{4}$ of hers at recess.

Each of the statements below is either true, false or not possible to tell from the information given. For each statement, put a tick (✓) to indicate your answer.

Statement	True	False	Not possible to tell
Sulaiman spent more money than Susan.			
Sulaiman had a larger fraction of his money left than Susan.			

26. Haron and Raj had an equal number of stamps at first. After Haron sold 26 stamps and Raj sold 66 stamps, the ratio of the number of stamps Haron had left to the number of stamps Raj had left was 5 : 1. How many stamps did Raj have at first?

Ans: _____ stamps

/ 4

Solutions at https://www.sgtestpaper.com/

27.

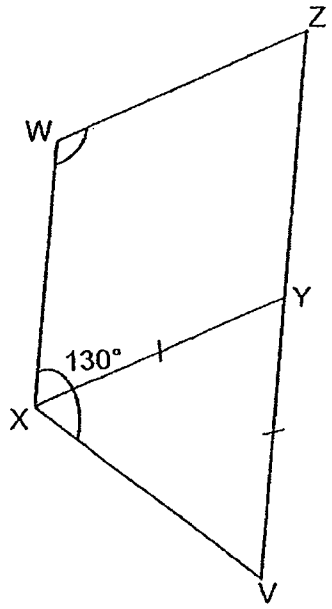

In the diagram below, WXYZ is a parallelogram and ZV is a straight line.

Given that XY = VY and ∠WXV = 130°, find ∠ZWX.

Ans: _____ °

/ 2

Solutions at https://www.sgtestpaper.com/

28.

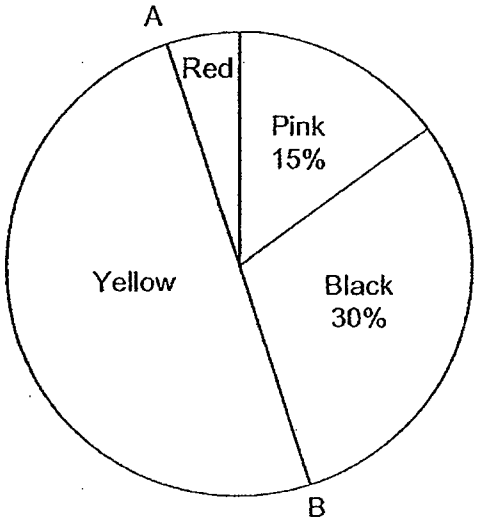

Pupils in a class were asked to choose a colour for their class T-shirt.
Their responses are shown in the pie-chart below. AB is a straight line.

What fraction of the pupils chose red for their class T-shirt?

Ans: _____

29. Mrs Tan has $(2n + 16)$ m of ribbon.
She gave away 13 m. Then she cut the remaining ribbon into 3 equal pieces.
What is the length of each piece of ribbon?

Ans: _____ m

/ 4

Solutions at https://www.sgtestpaper.com/

30.

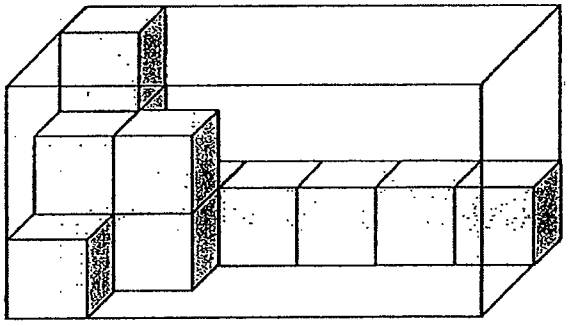

There are some identical cubes in a box as shown below. How many <u>more</u> cubes are needed to fill up the box?

Ans: _____

/ 2

Solutions at https://www.sgtestpaper.com/

Maha Bodhi School
2019 Preliminary Examination
Primary 6
Mathematics
Paper 2

Name : _____ ( )

Class : Primary 6 _____

Date : 27 August 2019

Duration: 1 h 30 min

INSTRUCTIONS TO CANDIDATES:

1. Write your Index No. in the boxes at the top right hand corner.
2. Do not turn over this page until you are told to do so.
3. Follow all instructions carefully.
4. Answer all questions.
5. Write your answers in this booklet.
6. The use of an approved calculator is expected, where appropriate.

Paper	Booklet	Marks Obtained	Max Marks
1	A		20
	B		25
2	-		55
Total			**100**

Parent's signature: _____

This booklet consists of **15** printed pages.

Solutions at https://www.sgtestpaper.com/

Questions **1** to **5** carry 2 marks each. Show your working clearly and write your answers in the spaces provided. For questions which require units, give your answers in the units stated. (10 marks)

1.

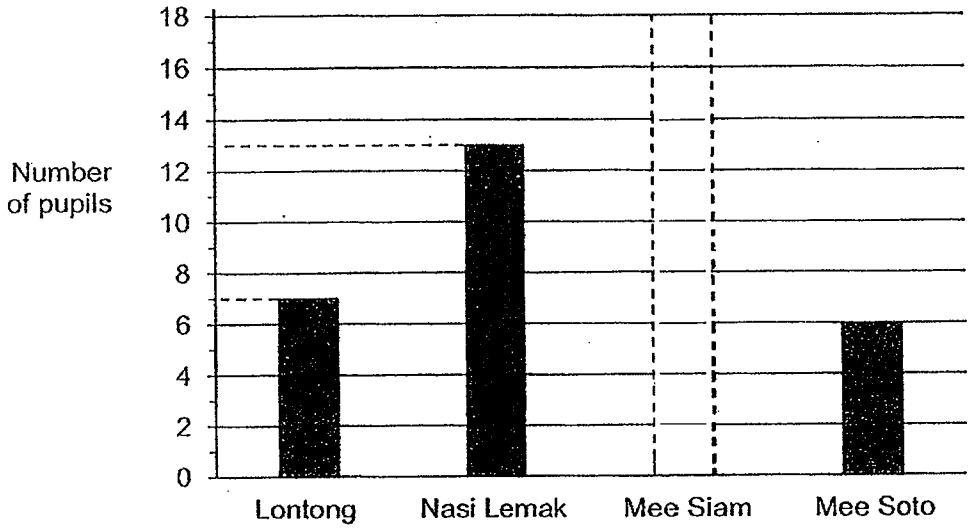

A class of 40 pupils was asked to name their favourite food. Each pupil chose one type of food. The bar for the number of pupils who chose Mee Siam as their favourite food has not been drawn.

Draw the bar for the number of pupils who chose Mee Siam as their favourite food in the graph above.

/ 2

Solutions at https://www.sgtestpaper.com/

2.

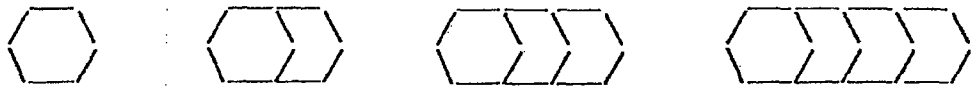

Figure 1 Figure 2 Figure 3 Figure 4

Each figure below is made up of identical lines. The first 4 figures are shown below. Based on the pattern observed in Figures 1 to 4, how many lines are needed to form Figure 101?

Ans: _____ lines

3. Three classes collected papers for recycling. 6A collected $4x$ kg, which is half of what 6B collected. 6B collected 5 kg more than 6C. How many kg of papers did they collect altogether?
Give your answer in terms of x in the simplest form.

Ans: _____ kg

/ 4

Solutions at https://www.sgtestpaper.com/

4.

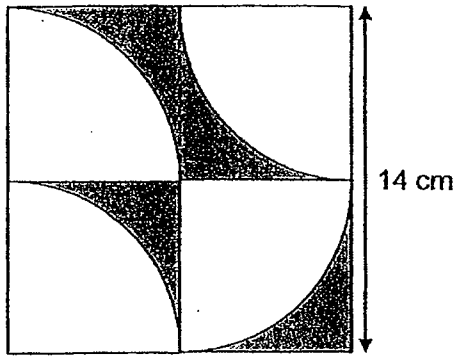

The figure below shows a square of side 14 cm and 4 identical quarter circles.

Find the area of the shaded parts. Take $\pi = \frac{22}{7}$

Ans: _____ cm^2

5. At a school event, 15 pupils were standing in a straight line at equal distances from each other. The distance between the third and tenth pupil was 12.11 m. What was the distance between the first and last pupil?

Ans: _____ m

/ 4

Solutions at https://www.sgtestpaper.com/

For questions **6** to **17**, show your working clearly and write your answers in the spaces provided. The number of marks available is shown in brackets [ ] at the end of each question or part-question. (45 marks)

6.

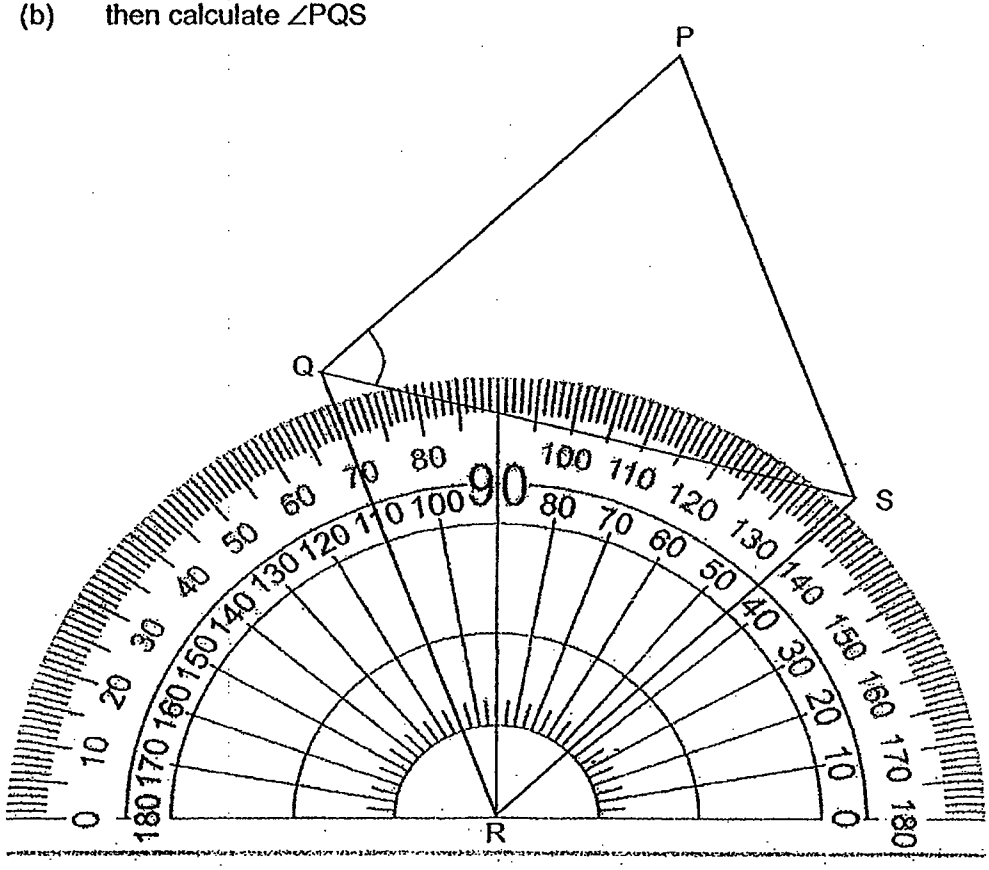

PQRS is a rhombus.

   (a) Using the protractor given, find ∠QRS

   (b) then calculate ∠PQS

Ans: (a) _____ [1]

(b) _____ [2]

/ 3

Solutions at https://www.sgtestpaper.com/

7.

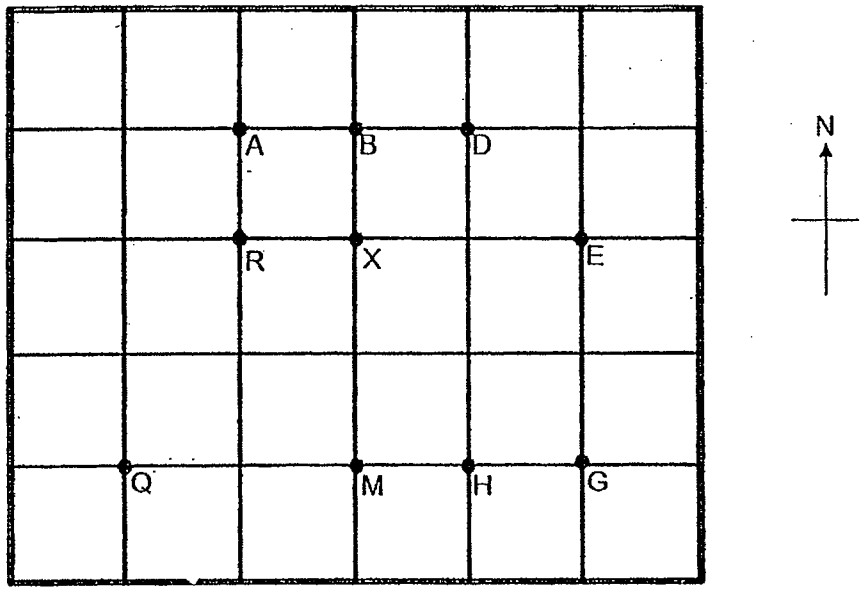

Some points are marked on the square grid shown in the diagram below.

(a) (i) Point X is west of Point _____ .

(ii) Point X is north-east of Point _____ .

(b) Sally was standing at Point X and she was facing Point D.
She then turned in an anti-clockwise direction until she was facing Point G.
How many complete right angles did she turn?

(c) REGQ and REGM are trapeziums with a pair of parallel sides.
Name 1 other such trapezium with RB as one of the parallel sides.

Ans: (a) (i) _____

(ii) _____ [1]

(b) _____ [1]

(c) Trapezium _____ [1]

/ 3

Solutions at https://www.sgtestpaper.com/

8. Jasmine and Kaixin started cycling at the same time along a 5.2 km track. Both of them did not change their speeds from start to finish. Jasmine cycled at 400 m/min. When she reached the end of the track, Kaixin was 780 m behind her.
What was Kaixin's cycling speed in m/min?

Ans: _____ [3]

/ 3

Solutions at https://www.sgtestpaper.com/

9.

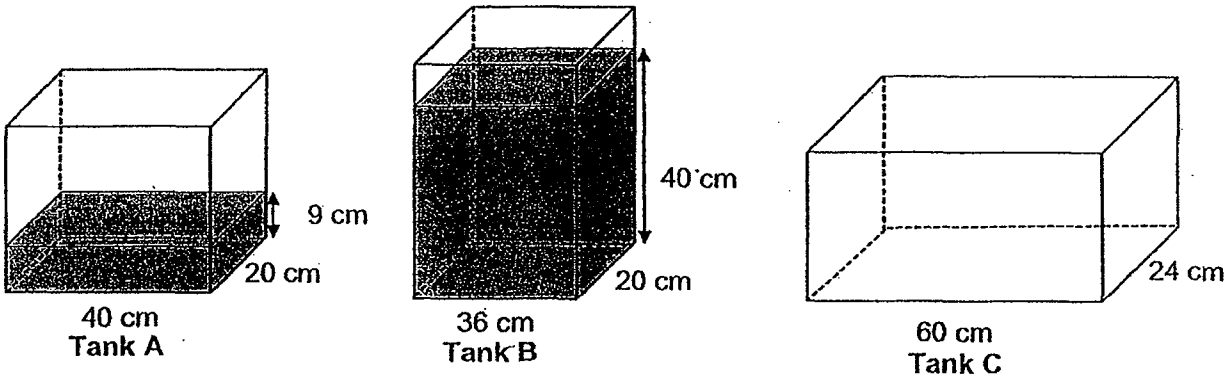

In the figures below, Tank A and Tank B are partially filled with water. All the water from both Tank A and Tank B is poured into Tank C. What is the height of water in Tank C?

Ans: _____ [4]

/ 4

Solutions at https://www.sgtestpaper.com/

10. Two groups of pupils sold handicrafts for charity. Card holders are sold at $15 each and photo frames are sold at $8 each. The table below shows the items sold by Group A.

Item	Number of items sold	Cost per item
Card holders	9	$15
Photo frames	12	$8

(a) What was the total amount of money collected by Group A?

(b) Group B sold as many handicrafts as Group A but collected an additional amount that is more than $50.
What could possibly be the number of card holders and photo frames sold by Group B?

Ans: (a) _____ [2]

(b) Card holders: _____

Photo frames: _____ [2]

/ 4

Solutions at https://www.sgtestpaper.com/

11. Three boxes, A, B and C, contain some marbles. Box C contains 272 marbles. Box A contains $\frac{3}{4}$ of the total number of marbles in Boxes B and C. The ratio of the number of marbles in Box B to the number of marbles in Box C is 1 : 2. How many marbles are there altogether in Boxes A and B?

Ans: _____ [3]

/ 3

Solutions at https://www.sgtestpaper.com/

12. Last year, the ratio of the number of men to the number of women who signed up for a marathon was 5 : 4. This year, the number of men increased by 30% and the number of women decreased by 50%. A total of 4675 men and women signed up for the marathon this year. What is the difference between the total number of people who signed up for the marathon in the two years?

Ans: _____ [3]

/ 3

Solutions at https://www.sgtestpaper.com/

13. Ali, Banu, Caixuan and Dave shared a bag of beads.

Ali had $\frac{1}{2}$ as many beads as Banu.

The total number of beads Ali and Banu had was $\frac{3}{5}$ the number of beads Caixuan had.

Dave had $\frac{2}{5}$ the total number of beads the four children had.

Dave had 52 beads more than Ali.

(a) What fraction of the beads did Banu have?

(b) How many beads did the children have altogether?

Ans: (a) _____ [2]

(b) _____ [2]

/ 4

Solutions at https://www.sgtestpaper.com/

14.

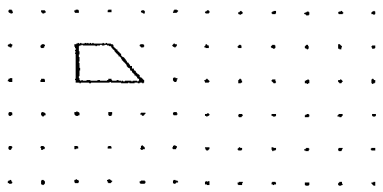

A unit shape in the form of a quadrilateral is drawn in the dot paper below.

It has an area of 2x units^2.

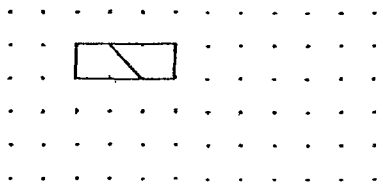

A quadrilateral with 2 lines of symmetry is formed when 2 such unit shapes are joined together as shown below.

Using the **smallest** number of unit shapes,

(a)

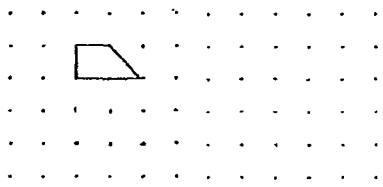

(i) form a square. [1]

(ii) find the area of the square in terms of x.

(b)

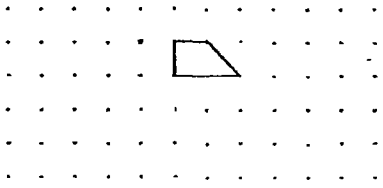

(i) form a quadrilateral that has only one line of symmetry. [1]

(ii) name the type of quadrilateral formed.

Ans: (a)(ii) _____ [1]

(b)(ii) _____ [1]

/ 4

Solutions at https://www.sgtestpaper.com/

15.

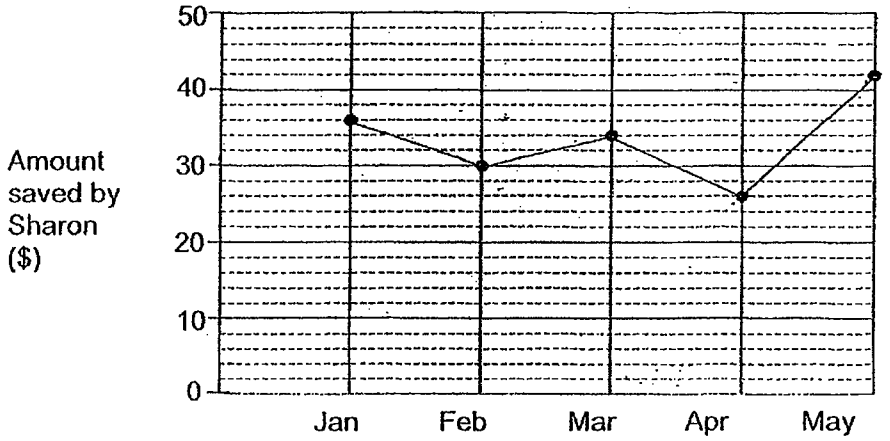

Sharon receives $50 from her father each month as pocket money. She spends some money and saves the rest. The line graph below shows the amount of pocket money she saved over a period of 5 months.

(a) What is her total savings from January to May?

(b) In which month did she spend the most?

(c) Sharon wants to buy a bicycle which costs $230. How many more months does she need to save after May so that she can buy the bicycle as soon as possible?

Ans: (a) _____ [1]

(b) _____ [1]

(c) _____ [2]

Solutions at https://www.sgtestpaper.com/

/ 4

16.

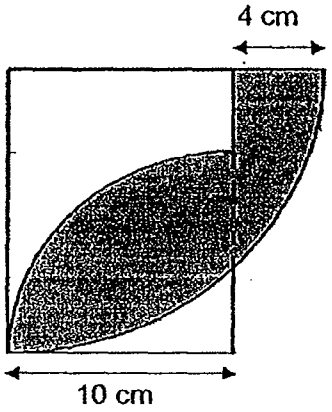

The figure below is formed by 2 quadrants and a rectangle overlapping one another.

The radius of the smaller quadrant is 10 cm.

Find the area of the shaded part of the figure.

Take $\pi = 3.14$

Ans: _____ [5]

/ 5

Solutions at https://www.sgtestpaper.com/

17. A man bought $\frac{3}{5}$ as many cartons of mangoes as papayas.

He paid \$540 for the mangoes and papayas.

The total cost of the mangoes was twice that of the papayas.

Each carton of mangoes cost \$28 more than each carton of papayas.

(a) How much did he pay for the mangoes?

(b) How many cartons of papayas did he buy?

Ans: (a) _____ [2]

(b) _____ [3]

/ 5

Remember to check your work!

~ End of Paper ~

Solutions at https://www.sgtestpaper.com/

Solutions at https://www.sgtestpaper.com/

SCHOOL : MAHA BODHI PRIMARY SCHOOL
LEVEL : PRIMARY 6
SUBJECT : MATH
TERM : 2019 PRELIM

PAPER 1 BOOKLET A

Q 1	Q2	Q3	Q4	Q5	Q6	Q7	Q8	Q9	Q10
4	3	2	2	2	3	3	3	3	2

Q 11	Q12	Q13	Q14	Q15
4	1	3	4	2

PAPER 1 BOOKLET B

Q16)	1700
Q17)	$6 \text{ x} 3 = 18$ $\frac{1}{2} \times 18 = 9$ $\frac{9}{30} = \frac{3}{10}$
Q18)	5 x 5 = 25 300 ÷ 25 = 12
Q19)	2.4 x 5 = 12 12 – 10.8 = 1.2
Q20)	3y + 3y + 3 = (6y + 3)
Q21)	$\frac{1}{2} \div 4 = \frac{1}{2} \times \frac{1}{4} = \frac{1}{8}$ $\frac{1}{8} = \frac{125}{1000} = 0.125$ = 0.125 x 3 = 0.375 = 0.5 + 0.375 = 0.875
Q22)	$12 - 4 = 8$ $\frac{1}{2} \times 8 \times 6 = 24cm^2$

Q23)

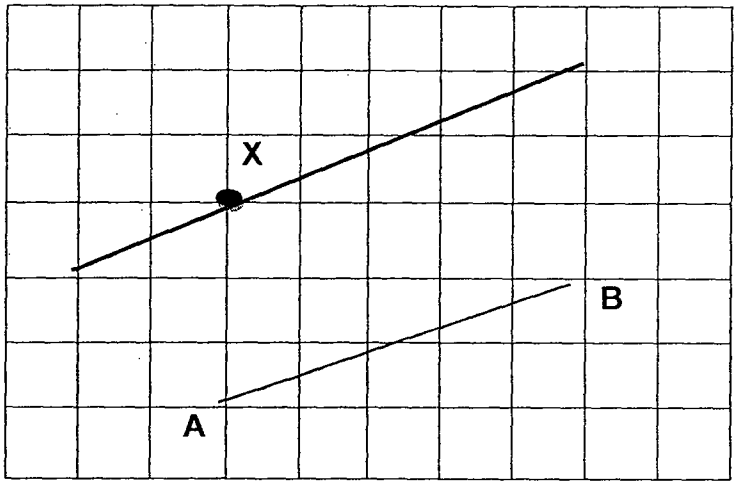

Q24)

Multiple of 4 : 4,8,12 **Multiple of 6 : 6,12**

3 x 5 = 15

2 x 8 = 16

15 + 16 = $31

Q25)

			√
		√	

Q26)

5 – 1 = 4

66 – 26 = 40

4 units = 40

1 unit = 40÷ 4 = 10

10 + 66 = 76stamps

Q27)

$< XVZ = 180° - 130° = 50\ °$

$< XVZ = < YXV = 50°$

$< XYV = 180° - 50° \times 2 = 80°$

$< ZYX = 180° - 80° = 100°$

$< ZYX = < ZWX = 100°$

Q28)

$\frac{1}{2} \times 100\% = 50\%$

$50\% - 15\% - 30\% = 5\%$

$= \frac{5}{100} = \frac{1}{20}$

Q29)

$\frac{2n+16-13}{3} = (\frac{2n+3}{3})m$

Q30)	$6 \times 3 \times 3 = 54$ $54 - 13 = 41$

PAPER 2

Q1)	7 + 13 + 6 = 26 40 – 26 = 14 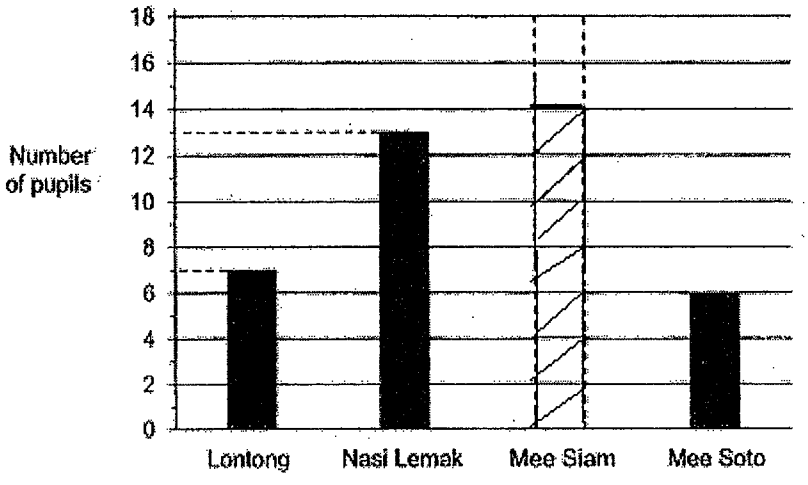
Q2)	$101 - 1 = 100$ $100 \times 4 = 400$ $6 + 400 = 406$ lines
Q3)	$4x \times 2 = 8x$ $8x - 5 + 8x + 4x = (20x - 5)$ kg
Q4)	$14 \div 2 = 7$ $\frac{22}{7} \times 7 \times 7 \times \frac{1}{4} = 38.5$ $7 \times 7 = 49$ $49 - 38.5 = 10.5$ $10.5 \times 4 = 42\text{cm}^2$
Q5)	$8 - 1 = 7$ $12.11 \div 7 = 1.73$ $15 - 1 = 14$ $1.73 \times 14 = 24.22m$
Q6)	a) $< QRS = < QPS = 66°$ b) $< PQS = < PSQ$

	$= \frac{180°-66°}{2} = 57°$
Q7)	a i)E ii)Q b)3 c)Trapezium RBEM
Q8)	$5200m \div 400m/min = 13min$ $5200m - 780m = 4420m$ $4420m \div 13min = 340m/min$
Q9)	$40 \times 20 \times 9 = 2700$ $36 \times 20 \times 40 = 28800$ $28800 + 7200 = 36000$ $36000 \div 60 \div 24 = 25$ cm
Q10)	a)9 x 15 = 135 12 x 8 = 96 96 + 135 = 231 b)Multiple of 7 : 7,14,21,28,35,42,49,56 15 – 8 = 7 56÷ 7 = 8 8 + 9 = 17 card holders 12 + 9 = 21 21 – 17 = 4 photo frames
Q11)	8 units = 272 1 unit = 272÷ 8 = 34 9 units = 34 x 9 = 306 4 units = 34 x 4 = 136 136 + 306 = 442
Q12)	17 units = 4675 18 units = $\frac{4675}{17} \times 18 = 4950$ 4950 – 4675 = 275

Q13)

a) A : B

1 : 2 $\rightarrow 3 \rightarrow \frac{3}{5}$

$1 \rightarrow \frac{1}{5}$

A : B : C

1 : 2 : $5 \rightarrow 8 \rightarrow \frac{3}{5}$

17 : B : C : D

1 : 2 : 5 : $\frac{8}{3} \times 2$

(1 : 2 : 5 : $\frac{16}{3}$) x3

3 : 6 : 15 : 16

$\frac{6}{3+6+15+16} = \frac{6}{40}$

b) A : B

1 : 2 x3

3 : 6

A : B : C

3 : 5 x3

9 : 15

Dave : All 4

2 : 5 x8

16 : 40

13 units = 52

40 units = $\frac{52}{13} \times 40 = 160$

Q14)

a i)

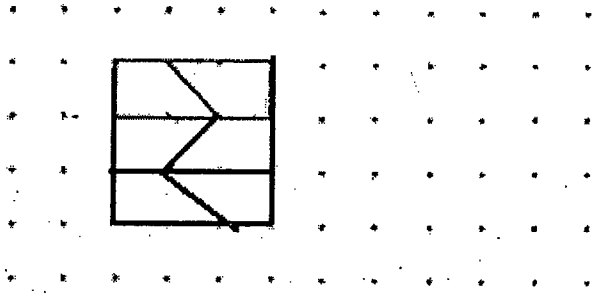

ii) $2x \times 6 = 12x$ units²

b i)

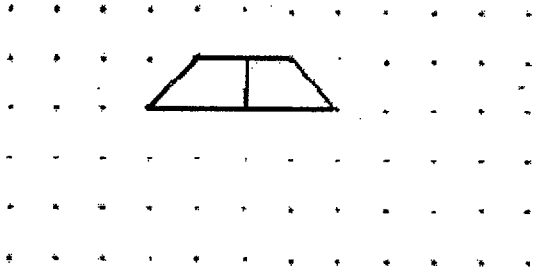

ii) Trapezium

Q15)	a)36 + 30 + 34 + 26 + 42 = 168 b)April c)230 – 168 = $62 2 more month
Q16)	10 + 4 = 14 14 x 10 = 140 3.14 x 10 x 10 x $\frac{1}{4} = 78.5$ 140 - 78.5 = 61.5 3.14 x 14 x 14 x $\frac{1}{4} = 153.86$ 153.86 – 61.5 = 92.36cm²
Q17)	$a)\ 540 \div 3 = 180$ $180 \times 2 = \$360$ $b) 180 \div 5 = 36$ $360 \div 3 = 120$ $120 - 36 = 84$ $84 \div 28 = 3$ $3 \times 5 = 15$